Policz i wpisz wynik. 4.15

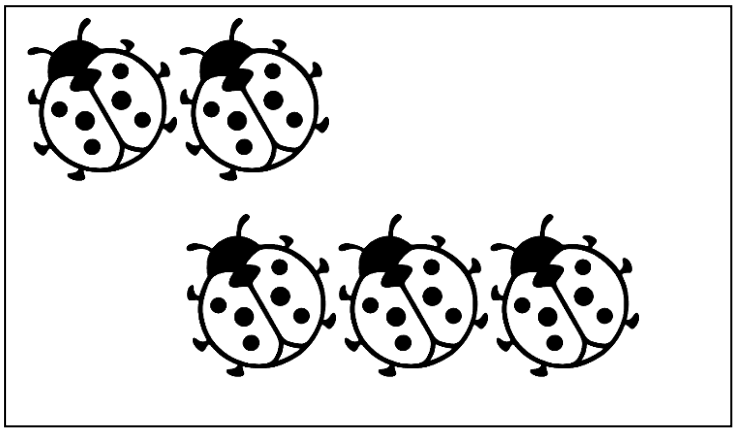

2 + 3 = __

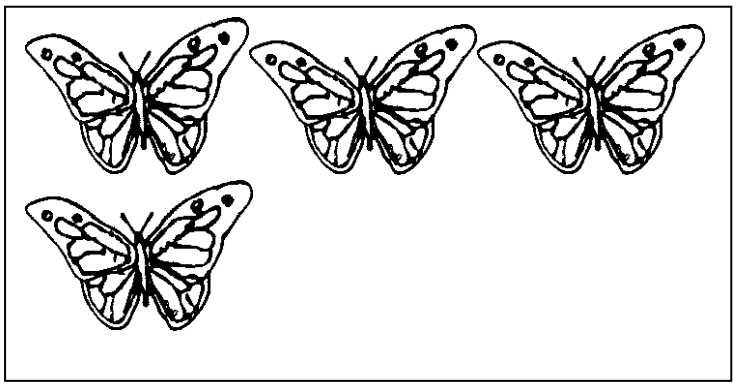

3 + 1 = ___

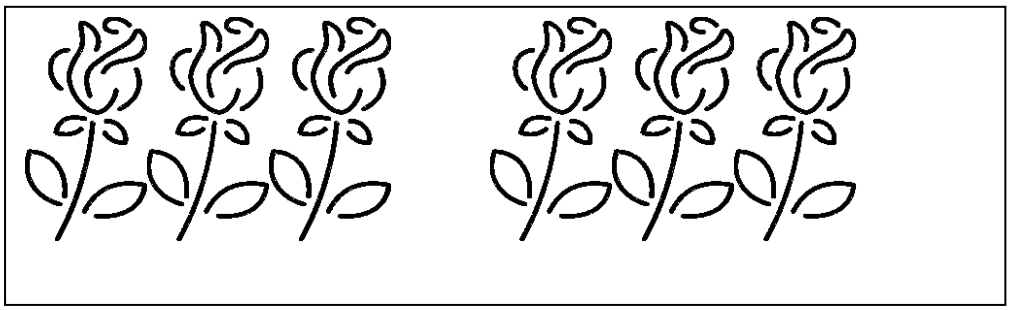

3+ 3 =___